Problems of the Day 2020

Day 17

1

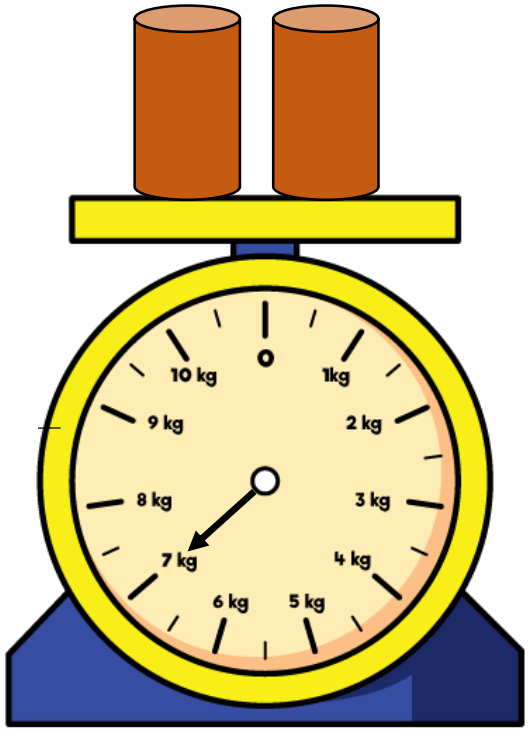

Mary measures the mass of 2 cylinders.

What is the mass of 10 of these cylinders?

2

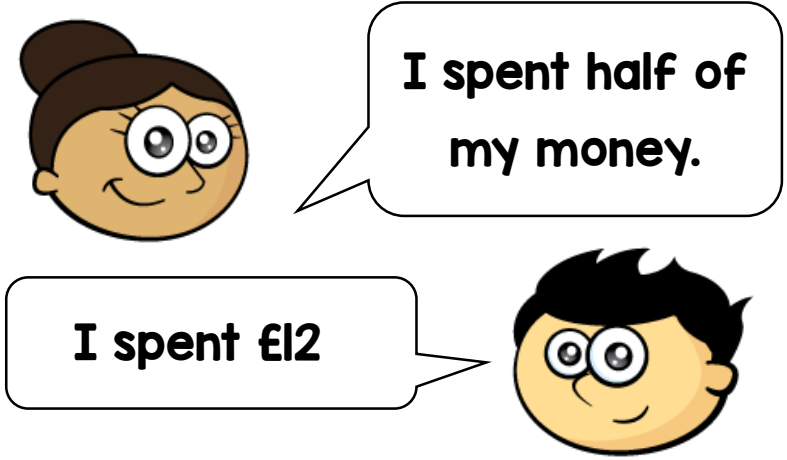

Jack and Dora each have some money.

They have the same amount left.

Dora spent £20

How much money did Jack have at the start?

White Rose Maths

Problems of the Day 2020

Day 17

1

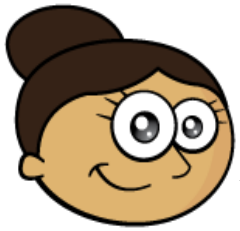

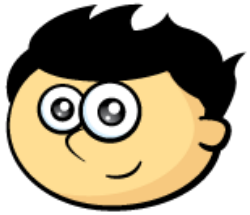

Jack and Dora each have some money.

I spent $\frac{1}{3}$ of my money.

I spent $\frac{1}{4}$ of my money.

They have the same amount left.

Dora spent £72

How much money did Jack spend?

2

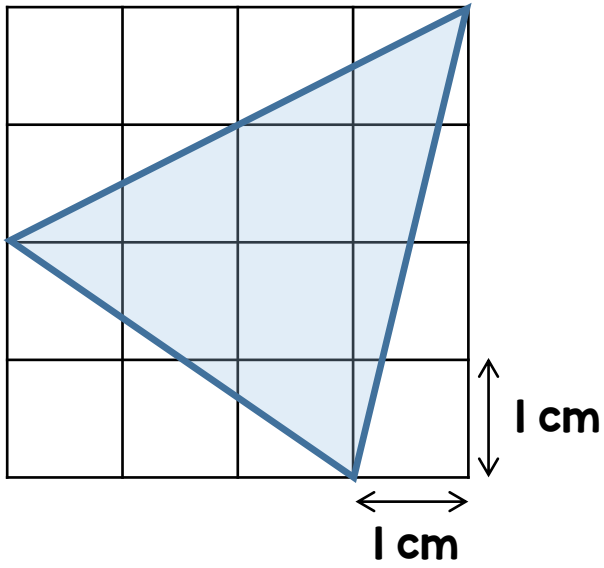

What is the area of the triangle?

3 Write down all the common multiplies of 4 and 6 that are less than 50

Show or explain your method.

White Rose Maths